Beanstalk
Worksheet

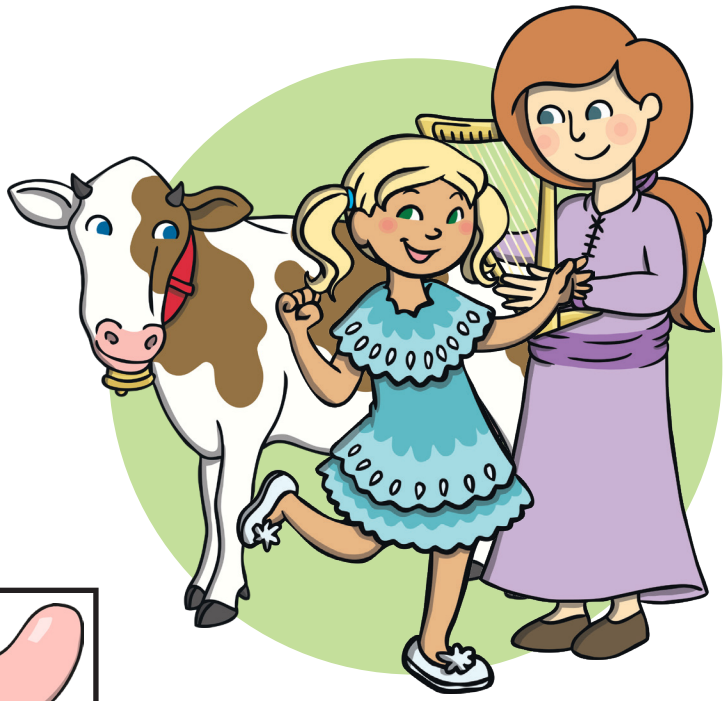

Activity 1

Q1.

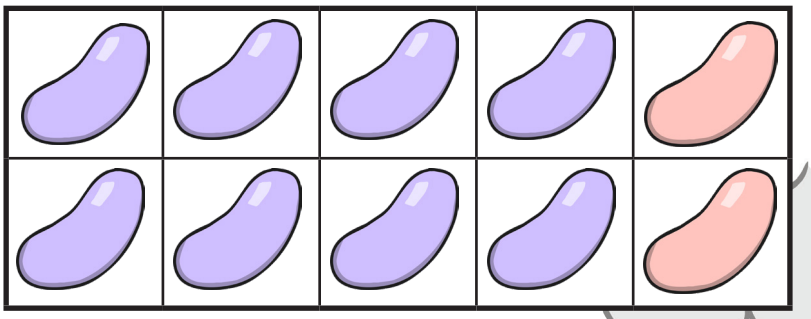

Here are some magic beans.

Complete the number bond.

◯ + ◯ = **10**

Q2.

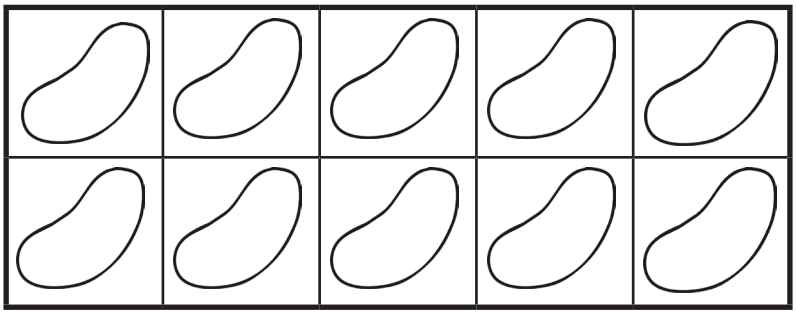

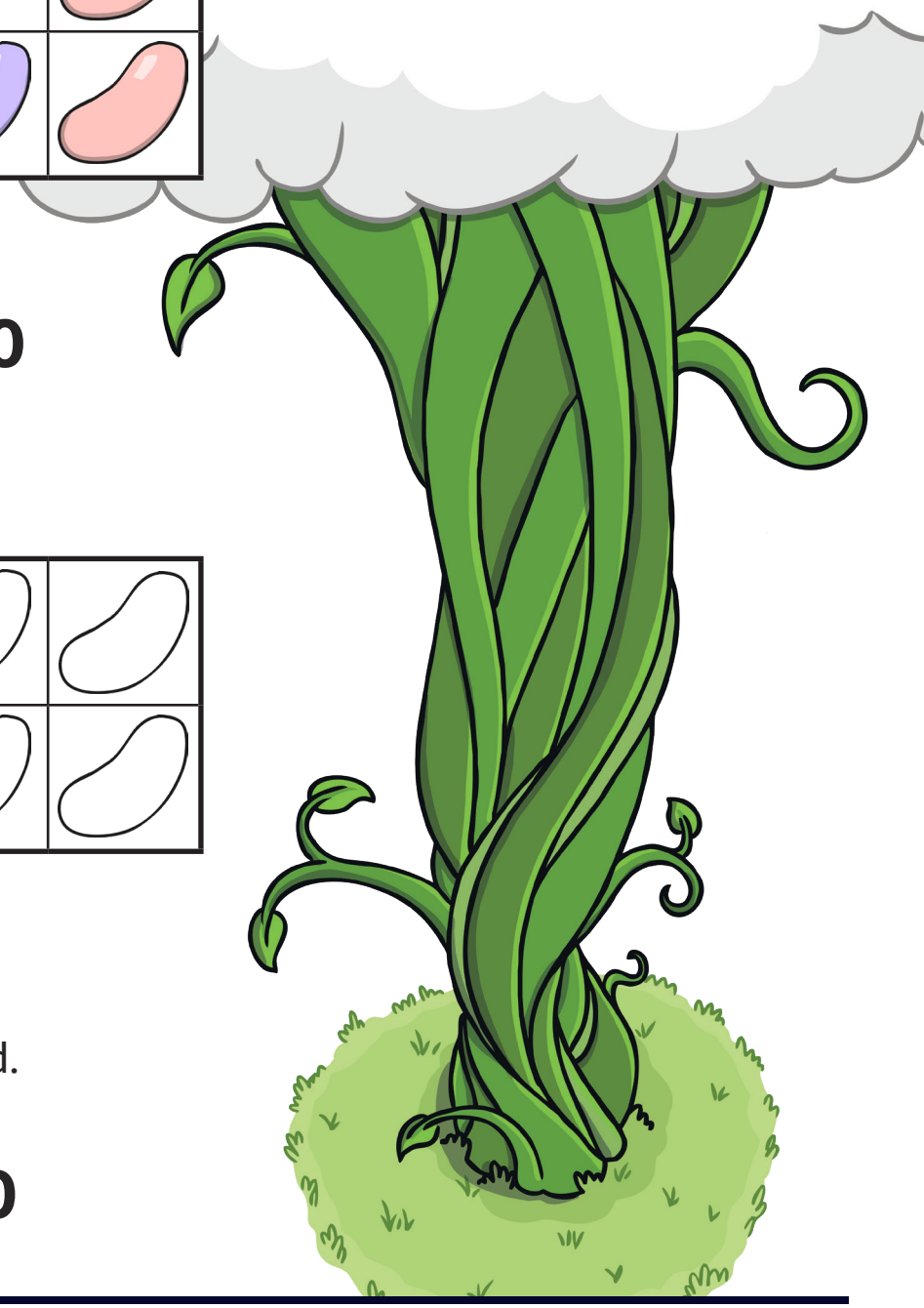

Here are 10 beans.

a) Colour 6 beans red.

b) Colour the rest blue

c) Complete the number bond.

◯ + ◯ = **10**

Activity 2

Q3.

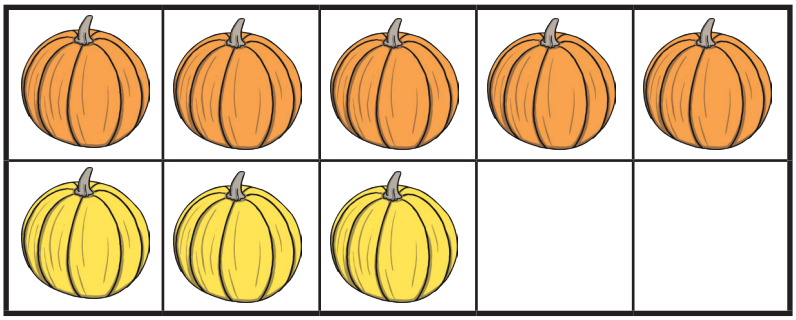

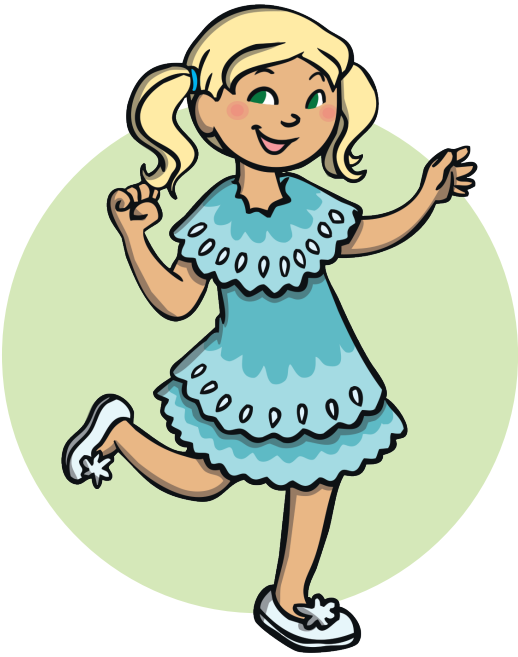

Here are 8 giant pumpkins.

Complete the number bond.

5 + ◯ = 8

Q4. Complete the part-whole models to show the number bonds.

a)

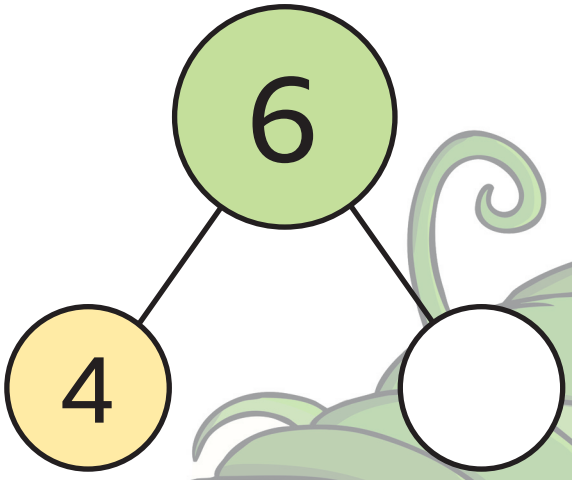

b)

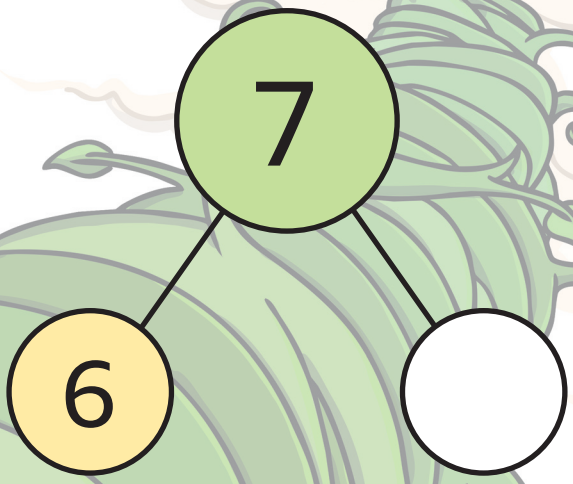

Activity 3

Q4.

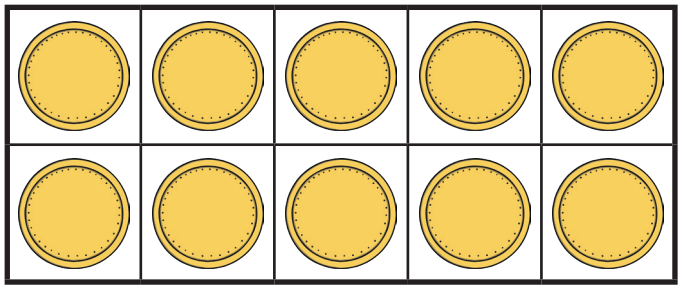

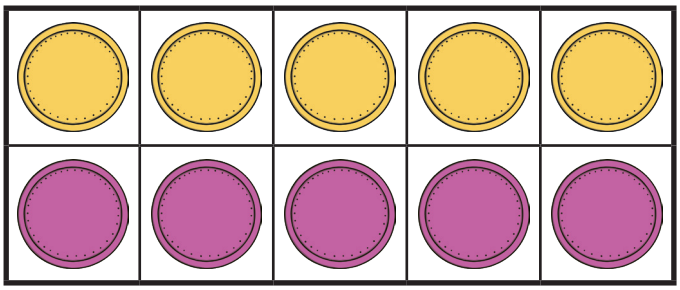

Here are some coins.

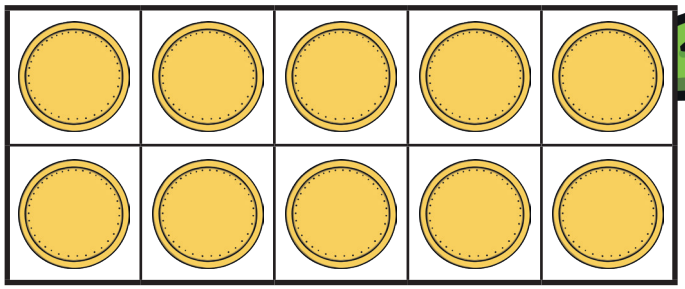

Complete the number bond.

15 + ◯ = 20

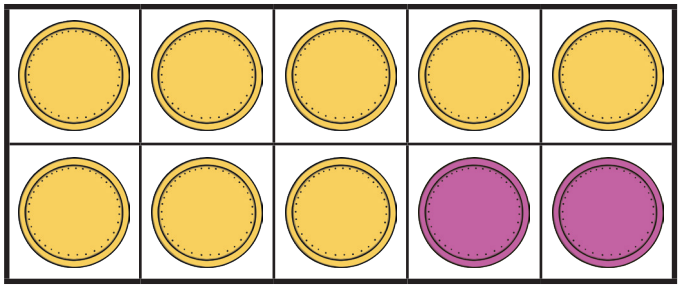

Complete the number bond.

18 + ◯ = 20

Activity 4

Q5.

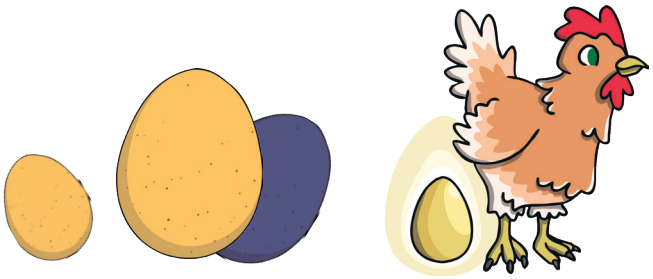

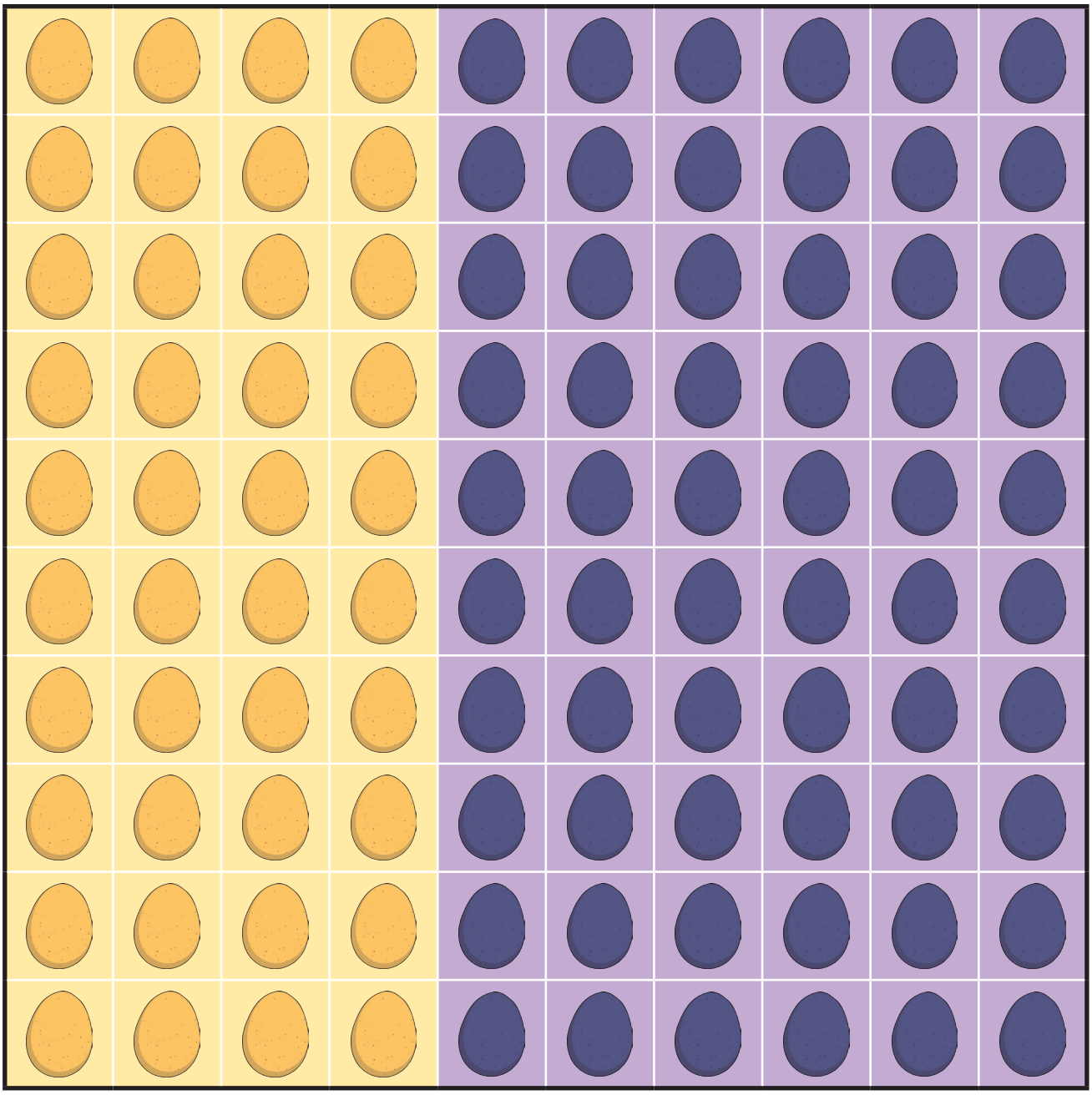

Here are 100 magic eggs.

Complete the number bond of 100.

40 + ◯ = 100