Activity 1: Match the adaptation to the right box and explain how they help harp seals.

1. _____

2. _____

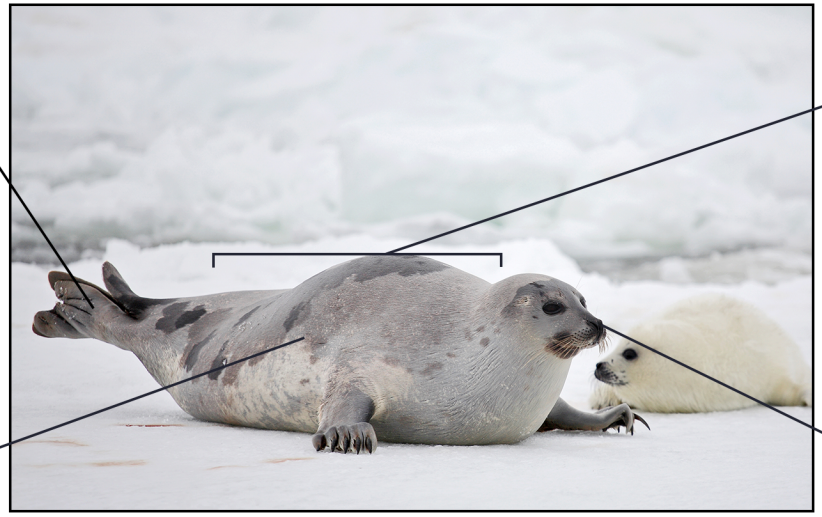

3. _____

4. _____

Streamlined body **Flippers** **Blubber** **Nostrils which close underwater**

Activity 2: Which container will have the highest water level increase when the ice melts - A or B and why?

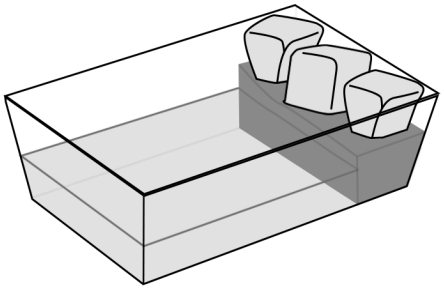

A

Land Ice

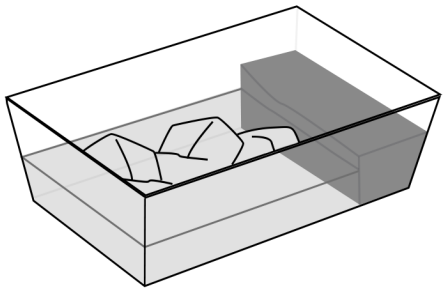

B

Sea Ice

I predict ☐ **because** _____

_____

Activity 3: What does each piece of equipment measure? Can you add the unit of measurement too?

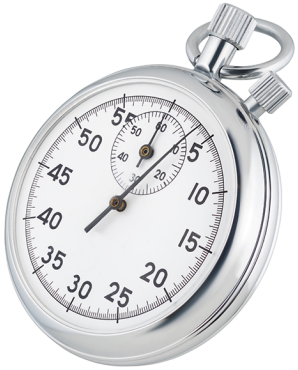

Stopwatch
Measurement
Unit

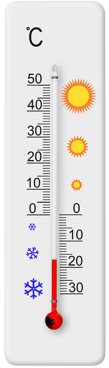

Thermometer
Measurement
Unit

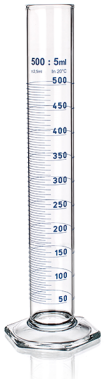

Measuring Cylinder
Measurement
Unit

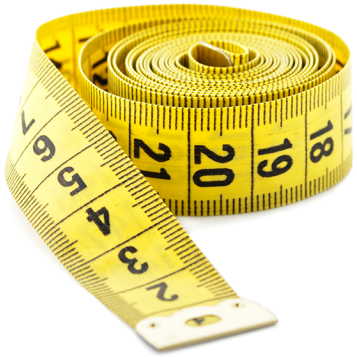

Tape Measure
Measurement
Unit

Length **Volume** **Temperature** **Time**

Seconds **Celsius** **Millilitres** **Centimetres**