Measuring angles with a protractor - answers

The measurements of the angles are given below:

a.

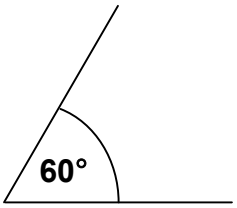

b.

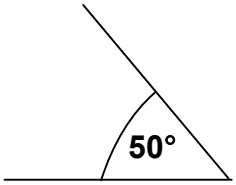

c.

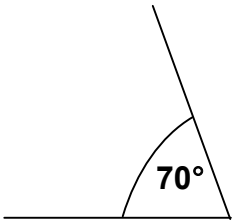

d.

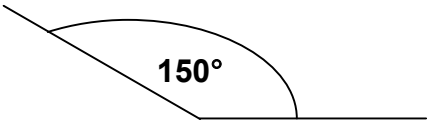

e.

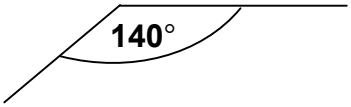

f.

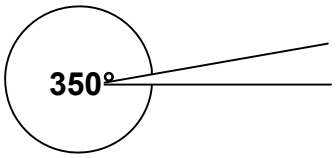

g.

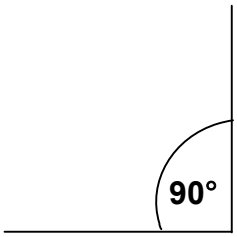

h.

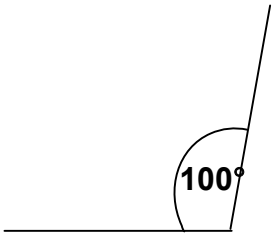

i.

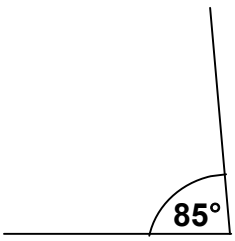

© BBC 2011 BBC