Regular shapes: tessellations - answers

The answers are given below.

1.

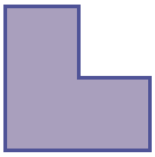

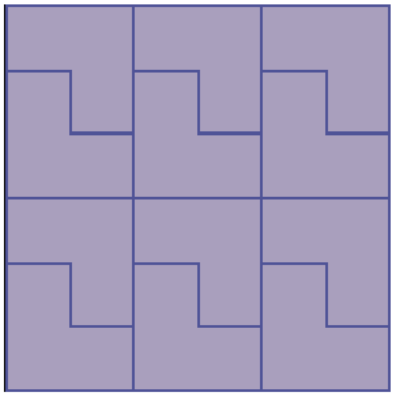

Use the shape below to continue the tessellation:

2.

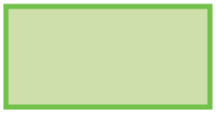

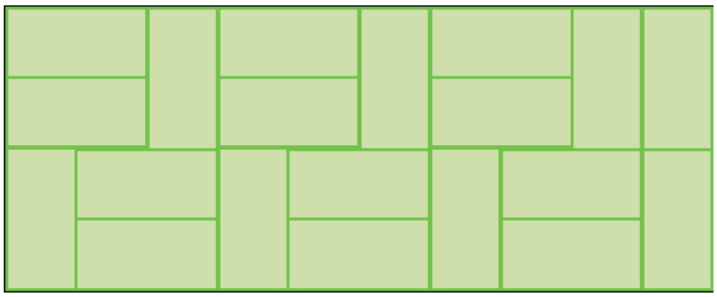

Use the shape below to continue the tessellation:

3.

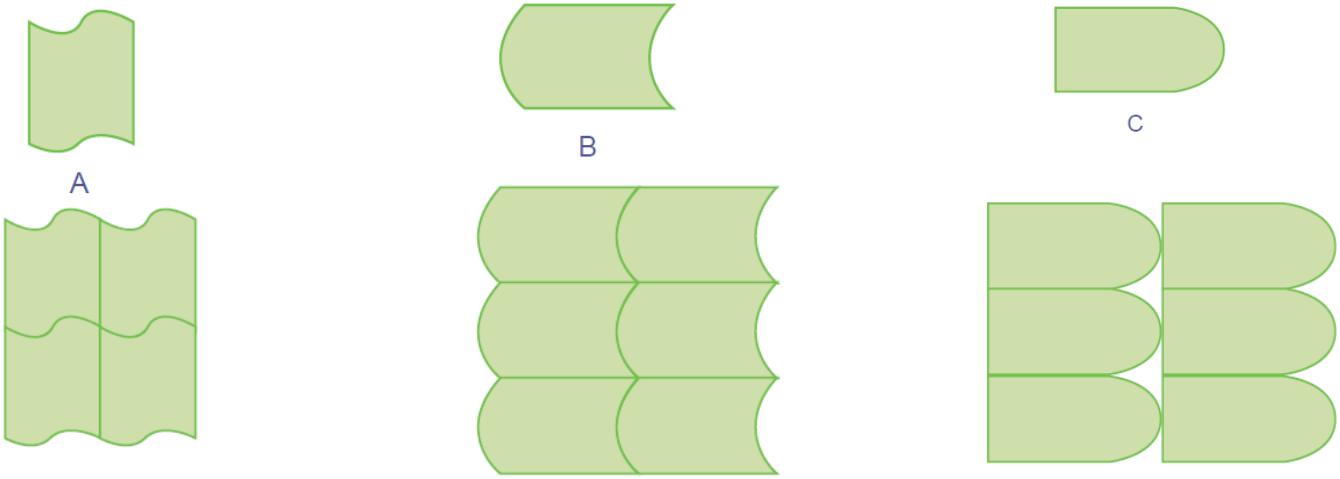

Which of these could not make a tessellation? Correct answer: **C**

© BBC 2011 BBC