Drawing lines of symmetry - answers

The answers are given below.

1.

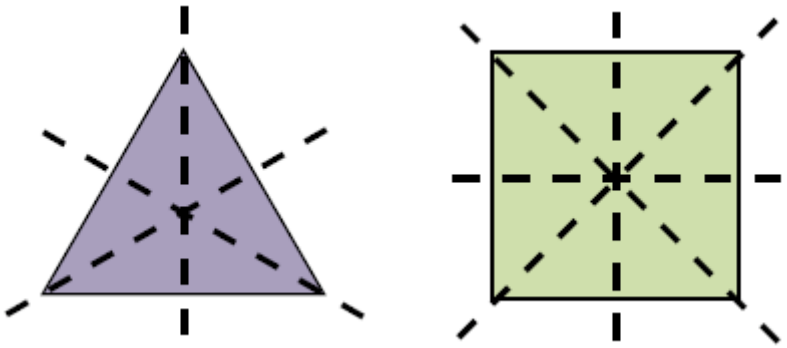

Draw the line(s) of symmetry on each shape.

2.

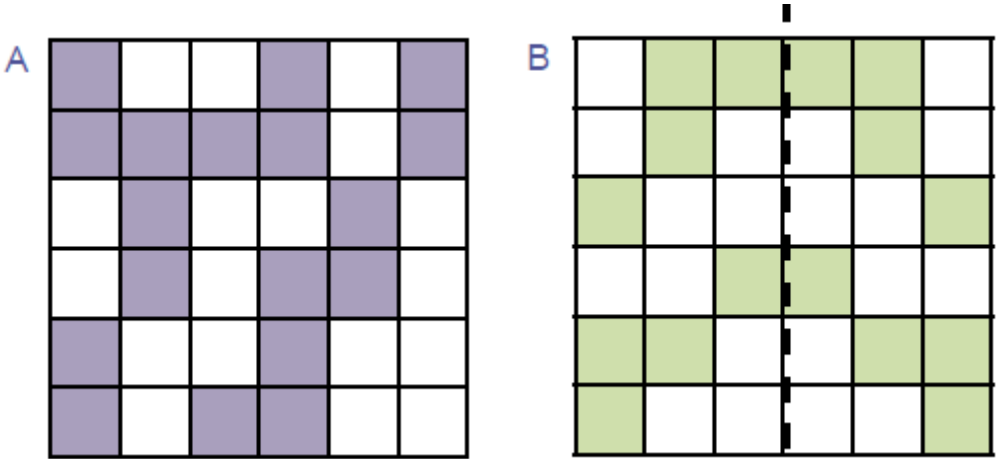

Which pattern is symmetrical? Draw in any lines of symmetry.
   Correct answer: **B is symmetrical and has one line of symmetry, as shown.**

3.

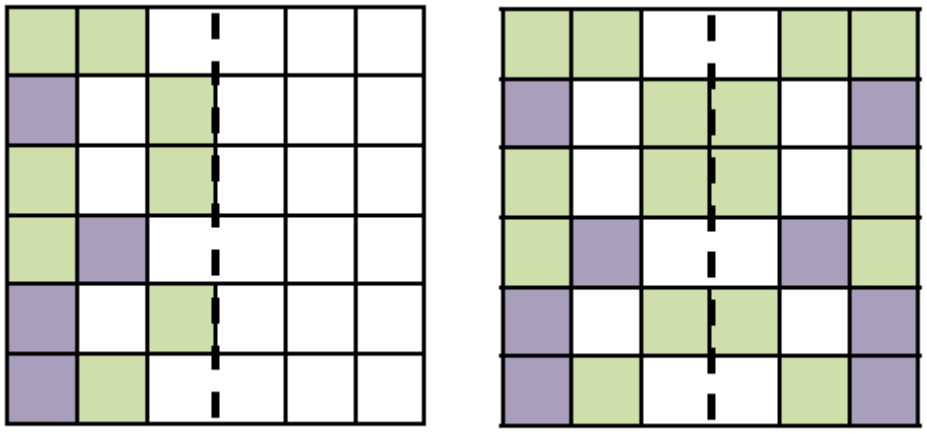

Complete this pattern using the dotted line as the mirror line.

© BBC 2011 BBC