Finding the perimeter of rectangles

Measure the sides of the following shapes in centimetres. Then add them up to find the perimeter.

1.

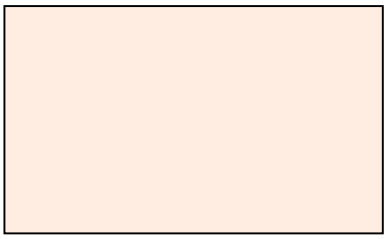

2.

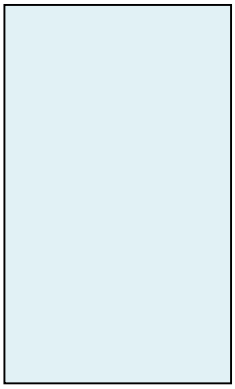

3.

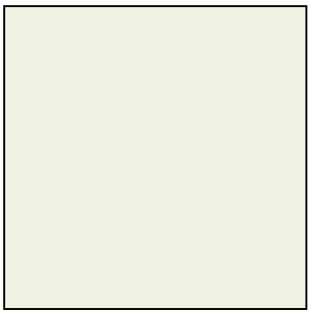

4.

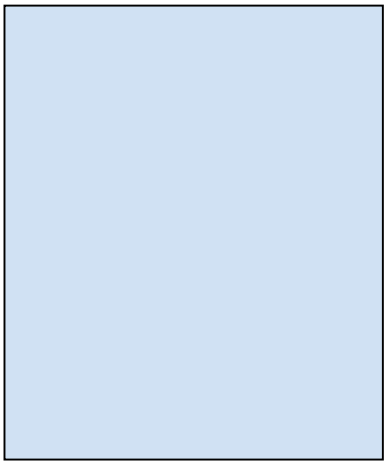

5.

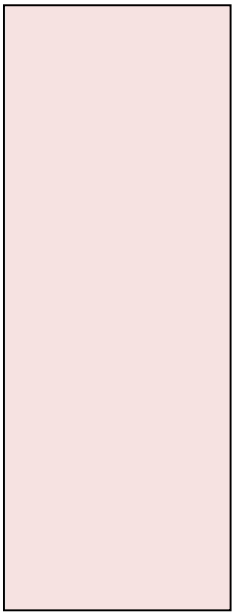

6.

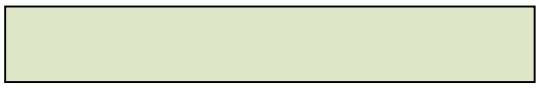

7.

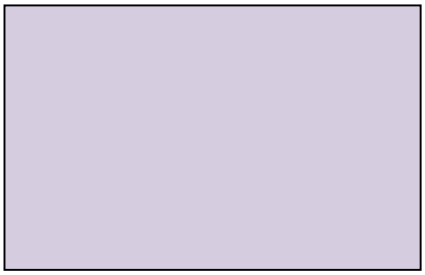

© BBC 2011 BBC