Skillswise

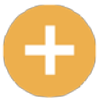

Measuring the perimeter

The **perimeter** is the distance around the edge of a shape.

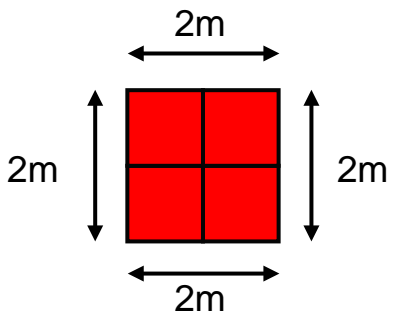	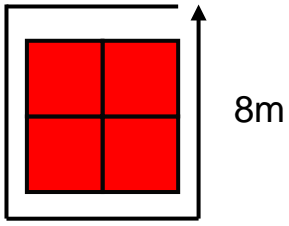
2 + 2 + 2 + 2 = 8	The perimeter is 8 metres (8m)

The vegetable plots at the allotment need new wooden borders around the perimeter. You need to know how much wood to buy. What is the perimeter of each of these plots? There are more on page 2.

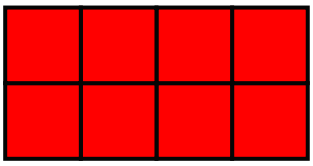	
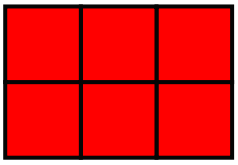	
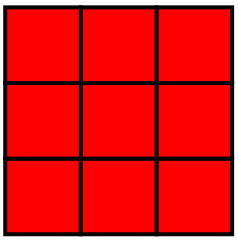	

 © BBC 2012 BBC

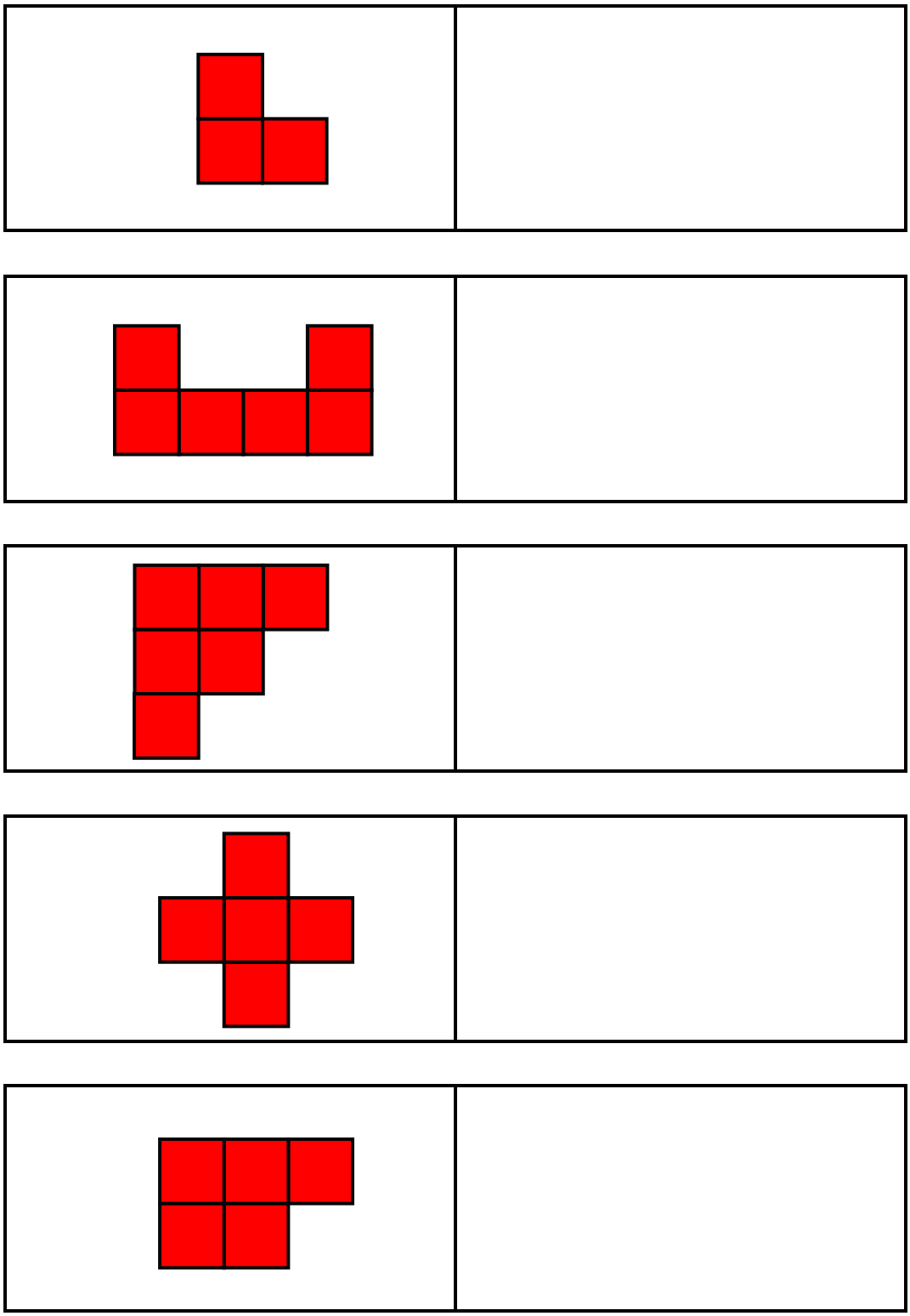

What is the perimeter of each of these plots? There are more on page 1.

© BBC 2012 BBC