Finding volume by counting

The shapes below are all made from centimetre cubes.

Work out the volume of each one.

Tip: count the cubes.

1.

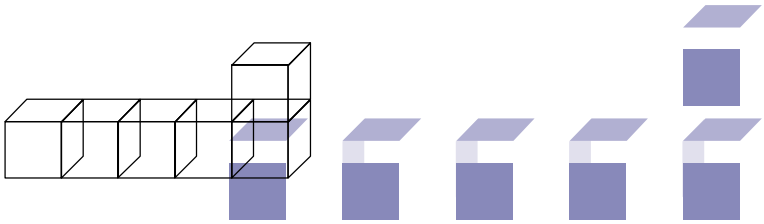

Volume: _____

2.

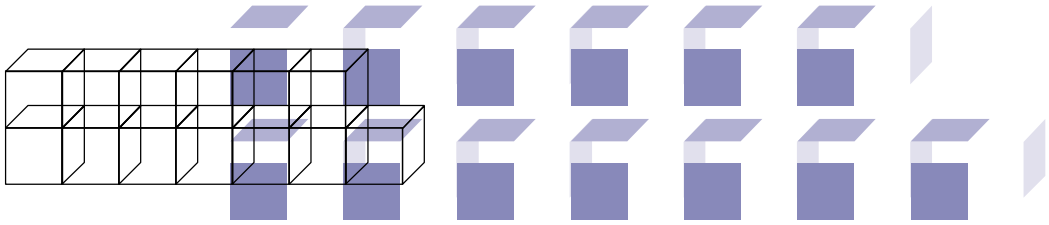

Volume: _____

3.

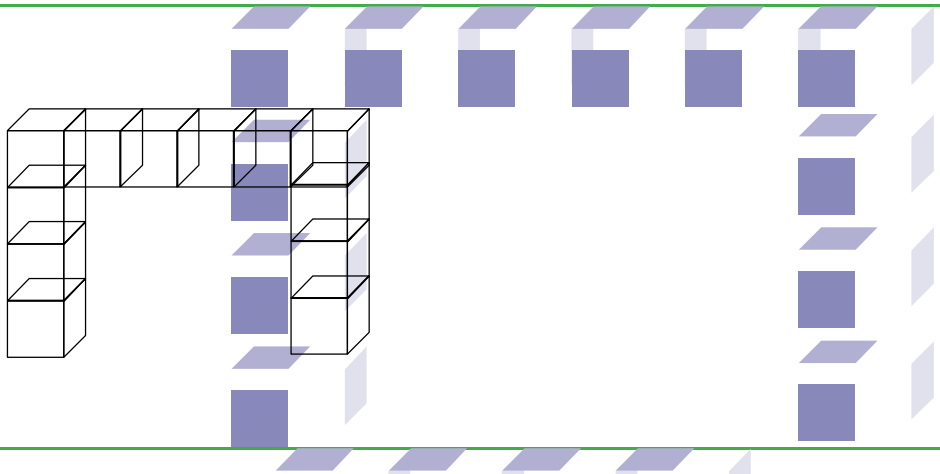

Volume: _____

4.

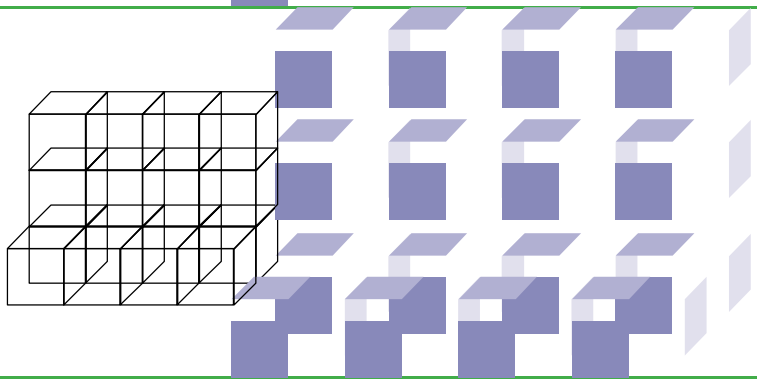

Volume: _____

© BBC 2011 BBC

Finding volume by counting

5.

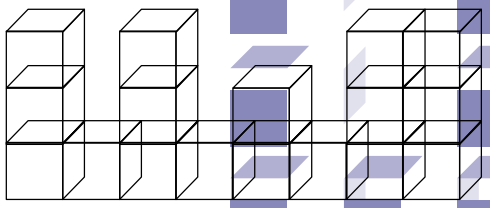

olume: _____

© BBC 2011