Percentage squares

Have a go at these questions.

1.

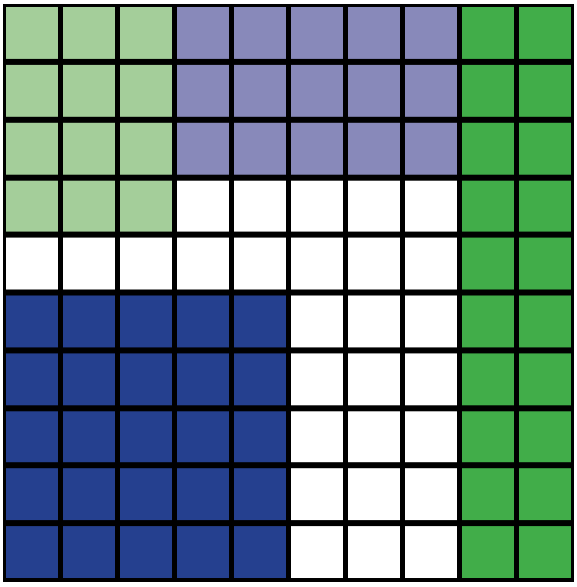

Match these percentages to the shaded parts: 20%, 25%, 12%, 15%.

2. What percentage of the grid in question 1 is not shaded? _____

3.

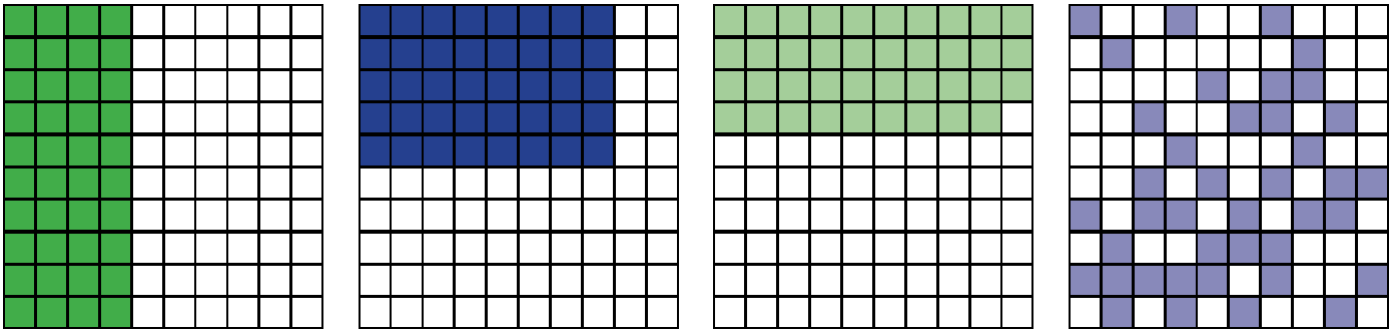

Which diagram that **does not** show 40%.

Now check your answers with the answer sheet.

© BBC 2011 BBC