Skillswise

# Calculating journey times

You are planning a journey. There will be some walking and some use of public transport. You need to work out how long your whole journey will take. The first has been done for you. Make up your own journeys in the blank squares.

| Walking | Public transport | Walking | Total journey time |
|---|---|---|---|
| 3 minutes | 5 minutes | 2 minutes | 10 minutes |
| 5 minutes | 10 minutes | 5 minutes | |
| 2 minutes | 12 minutes | 8 minutes | |
| 15 minutes | 15 minutes | 10 minutes | |
| | | | |
| | | | |


© BBC 2012 BBC